Clock worksheets – draw the hands

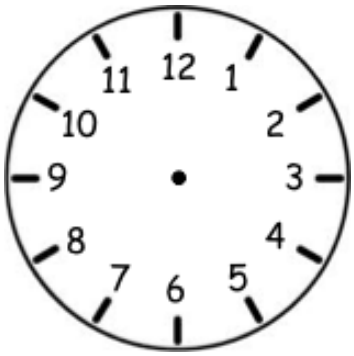

12:30

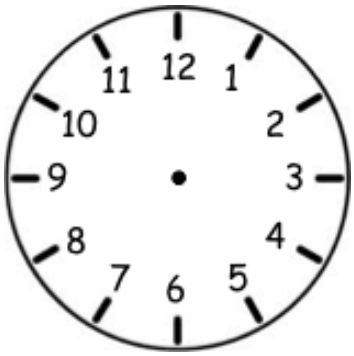

1:15

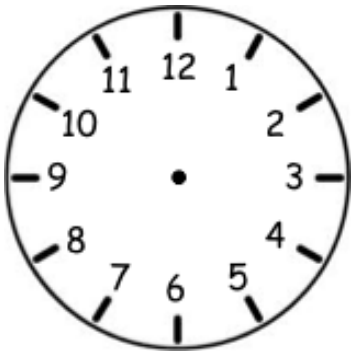

Quarter to 10

To access the 4 complete worksheets, with 12 clocks on each worksheet, at these levels of difficulty:

- to the quarter hour (15-minute intervals)
- to 5-minute intervals
- to 1-minute intervals
- in the 24-hour clock

visit

http://www.saveteacherssundays.com/maths/year-3/109/clock-hands/

where you will also find similar worksheets for other year groups

Save Teachers' Sundays

© www.SaveTeachersSundays.com 2013